ARMY PUBLIC SCHOOL GWALIOR
CLASS - IV
ACADEMIC SESSION 2024-25
WORKSHEET (SELF –ASSESSMENT)

Subject: English **Assignment No. : 7**

Allotment Date: 31 December 2024

S. NO.	QUESTIONS	MARKS	NATURE
1.	**SECTION-A (READING)** In a dense forest, a small hungry cat named Gullu was wandering here and there in search of food when she saw Pinku the rabbit, and Minku the squirrel playing on a tree. Some delicious fruits were hanging high on that tree. Gullu was so small that She did not know how to climb the tree, Gullu asked Pinku and Minku for help since she was a cat, both Minku and Pinku were afraid of her but seeing her plight, Pinku and Minku decided to help her. Pinku and Minku quickly plucked some fruits from the tree and gave them to the little cat, Gullu eagerly started eating those fruits and satisfied his hunger, Gullu thanked Pinku and Minku for their kindness. Pinku and Minku were happy to help and realized that they had been mistaken about Gullu earlier. The three of them became close friends, and whenever they found someone in need, they were always ready to help, knowing that friendship and kindness were the true treasures of the forest. **Questions:** 1. Who were the main characters in the story? 2. What was Gullu searching for in the forest? 3. Why couldn't Gullu climb the tree to reach the fruits? 4. How did Pinku and Minku initially feel about helping Gullu? 5. What did Pinku and Minku do to help Gullu? 6. What lesson did Pinku, Minku, and Gullu learn by the end of the story? How long have sea turtles existed on Earth?	6	**Reading & Understanding**
2.	**CREATIVE SKILL** Write a paragraph describing a time when you helped someone else and how it made you feel in about 120-140 words.	3	**Communication Skill**

3.	**SECTION-B (GRAMMAR)** **Change the following sentences from active to passive voice.** 1. Ranjni teaches Sanskrit. 2. We respect our elders.	2	**Understanding and analytical**
4.	**Choose the correct interjections to fill in the gap.** 1. ------ ! We have lost the match. a) Hurray b) Oouh c) Ah 2. -------- ! The waterfall is so wonderful. a) Hey b) Bravo c) Wow	2	**Interdisciplinary**
5.	**Fill in the blanks as indicated.** . 1. _____ TV is bad for our eyes. (gerunds) 2. I like _____ horror movies..(infinitives)	2	**Evaluation**
6.	**Answer the following questions**. a) Why did King Krishnadevaraya admire Tenali Rama? b) How did the priest, make the puppet? c) What gave the priest a brilliant idea of making a puppet?	3	**Understanding**
7.	**Answer the following questions. [20-30 words]** What is the root cause of success?	2	**HOTS**

ARMY PUBLIC SCHOOL GWALIOR
CLASS - IV
ACADEMIC SESSION 2024-25
WORKSHEET (SELF –ASSESSMENT)

Subject: Hindi **Assignment No. : 7**

Allotment Date: 31 December 2024

संख्या	प्रश्न	अंक	प्रकृति
प्र1.	**निम्नलिखित मूल्यपरक प्रश्नों के उत्तर दो।** हमारे देश के विभिन्न राज्यों और वहाँ मनाये जाने वाले त्योहारों के नाम लिखें ।	3x1=3	**बोधात्मक**
प्र2.	**निम्नलिखित शब्दों के अर्थ लिखो–** (क) दिनचर्या – (ख) विनाशलीला – (ग) पौत्री – (घ) प्रवास – (ङ) इति - (च) उपजाऊ –	6x1=6	**तर्कशक्ति**
प्र 3	**"जल ही जीवन है" विषय पर** 100–150 **शब्दों में अनुच्छेद लिखो** ।	5x1=5	**रचनात्मक**

प्र 4	निम्नलिखित प्रश्नों के उत्तर दो। (क) दादाजी शांति निकेतन में समय कैसे बिताना चाहते हैं? .... (ख) दादाजी पत्रलिखते-लिखते बीच में उठकर कहाँ गए थे ? .... (ग) जल व्यर्थ न हो इसके लिए हमें क्या करना चाहिए ?	3x2=6	**विश्लेषणात्मक**

ARMY PUBLIC SCHOOL GWALIOR
CLASS - IV
ACADEMIC SESSION 2024-25
WORKSHEET (SELF –ASSESSMENT)

Subject: Mathematics **Assignment No. : 7**

Allotment Date: 31 December 2024

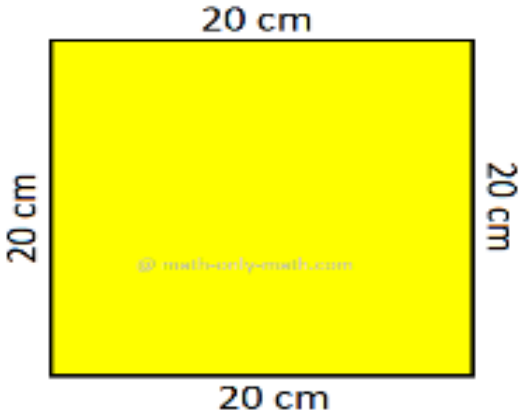

S. NO.	QUESTIONS:	MARKS	NATURE
1	**Fill in the blanks:** (a) In a day, the hour hand takes _____ rounds of the clock. (b) An hour has _____ minutes. (c) An equilateral triangle has all its sides of _____ length. (d) The polygon having 5 sides is called a _____.	**4×1 = 4**	Observation
2	**Rewrite the following time using am or pm:** (a) 6:20 in the evening _____ (_____) (b) Quarter to three afternoon _____ (_____) (c) Half past three at night _____ (_____) (d) Five minutes to ten at night _____ (_____)	**4×1 = 4**	Mental Ability
3	**Find the perimeter of the following figures:** (a) Square with each side of length 7 cm (b) Triangle with side lengths 3 cm, 6 cm, and 8 cm (c) Rectangle with l = 8 cm and b = 6 cm (d) Equilateral triangle with each side measuring 6 cm	**4×1 = 4**	Decision Making
4	**Convert the following as directed:** (a) 345 seconds into minutes (b) 5760 seconds into hours (c) 3 minutes 15 seconds into minutes (d) 12 hours into minutes	**4×1 = 4**	Understanding
5	**Find the areas of the given figures:**	**4×1 = 4**	Problem-Solving

20 cm
20 cm
20 cm
20 cm

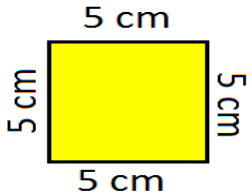
5 cm
5 cm
5 cm
5 cm

(iii)

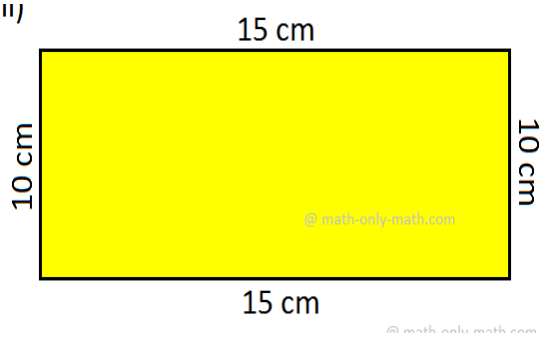
15 cm
10 cm
10 cm
15 cm

(i)

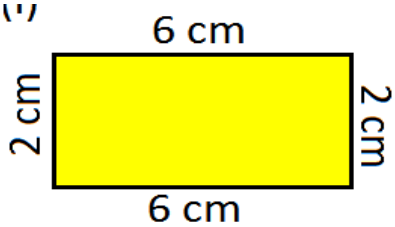
6 cm
2 cm
2 cm
6 cm

ARMY PUBLIC SCHOOL GWALIOR
CLASS - IV
ACADEMIC SESSION 2024-25
WORKSHEET (SELF –ASSESSMENT)

Subject: EVS **Assignment No. : 7**

Allotment Date: 31 December 2024

S. NO.	QUESTIONS	MARKS	NATURE
Q1	_____ is not a famine food. a. Yam b Tomato c. Both a and b	**1x1=1**	Information
Q2	Choose the correct option. 1. ------- has breathing root. a. mango b. banyan c. mangroves 2. Gram has------- roots. a. fibrous b. tap c. edible	**2X1=2**	Understanding
Q3	Why do the grasses have fibrous root? _____ _____	**2x1=2**	HOT
Q4	i. Why do the trees fall down during heavy rainfall, whereas, there is no effect on grasses? _____	**2x2=4**	Interdisciplinary

	_____ ii. What is rainwater harvesting? _____ _____		
Q5	i. How small and big may be a map? Explain with example. _____ _____ _____	**3x2=6**	Analytical Skill
	ii. Justify the importance of recycling waste?		Critical Thinking and Problem Solving
	_____ _____		
Q 6.	i. What are stars? ii. What is satellite of Earth? iii. Who are cartographers? iv. Name the largest continent? v. What is another name of Chamoli located in the state of Uttrakhand. _____ _____	**1x5=5**	Comprehension

ARMY PUBLIC SCHOOL GWALIOR
CLASS - IV
ACADEMIC SESSION 2024-25
WORKSHEET (SELF –ASSESSMENT)

Subject: Computer **Assignment No. : 7**

Allotment Date: 31 December 2024

S.NO.	QUESTIONS	MARK	NATURE
1.	Tick the correct answer. 1. We can change how a sprite looks by giving it a different_____. a. Prop b. Costume c. Sprite 2. Snapping the blocks together into stacks is called_____. a. Costume b. Stage c. Script 3. _____block makes the Sprite's legs move, like it is walking. a. Next Costume b. Motion c. Pen Down 4. _____ sprite button is used to create a new sprite. a. Draw New b. Paint New c. Select New	1X4=4	Interdisciplinary

2.	Fill in the blanks. 1. Scratch provides _____ different options for adding sprite to our applications. 2. Stage provides the _____ upon which sprites are displayed and interact with one another. 3. A _____ is a set of repeatable instructions that we can store to carry out later.	1X3=3	Analytical Skill
3.	**Answer the following.** 1. What does changing the costume mean? 2. What are the various ways of changing backdrop of stage? 3. What do you mean by the Forever block? Why is it used?	1 X3=3	Analytical Skill

ARMY PUBLIC SCHOOL GWALIOR
CLASS - IV
ACADEMIC SESSION 2024-25
WORKSHEET (SELF –ASSESSMENT)

Subject: Art and Work Education **Assignment No. : 7**

Allotment Date: 31 December 2024

S.NO	QUESTIONS	MARKS	SKILLS/ COMPETENCIES
1.	**What is the shape with four equal sides?** **i)** Rectangle **ii)** **Square** iii) Triangle	1	**Creativity**
2.	**Which of these is a basic shape?** **a)** Cube **b)** **Circle** **c)** Sphere	1	**Creativity**
3.	**A cube is a _____.** **a)** One dimensional shape **b)** Two dimensional Shape **c)** **Three dimensional Shape**	1	**Creativity**
4.	**What is the shape of a football?** **a)** Cube **b)** **Sphere** **c)** Cuboid	1	**Creativity**
5.	**What is the shape of a birthday cap?** **a)** **Cone** **b)** Square **c)** Circle	1	**Creativity**
6.	**Texture is the physical feel of _____.** **a)** **smooth** **b)** Coloured paper **c)** Painting	1	**Creativity**
7.	**Which of these is a type of Texture?** **a)** Pulp **b)** **Bumpy** **c)** Line	1	**Creativity**

8.	**We can make Texture with dry brushing.** **a) True** b) False	**1**	**Creativity**
9.	**Sandpaper is very smooth.** a) True **b) False**	**1**	**Creativity**
10. A B C	**Which among these is the picture of Texture?** 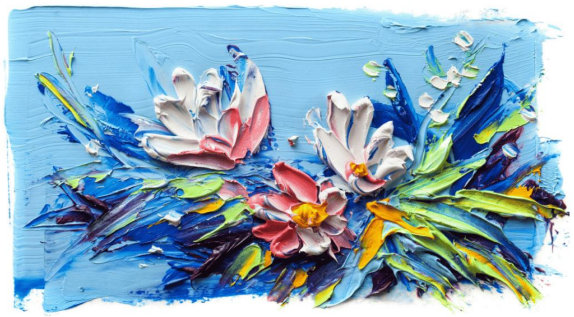 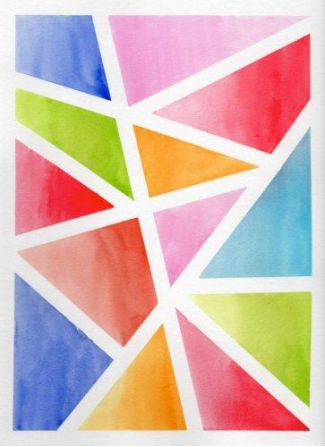 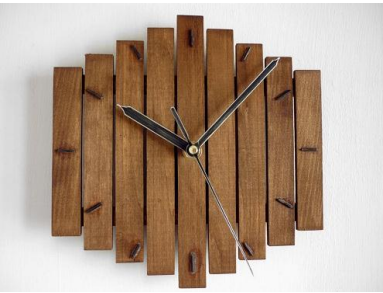	**1**	**Creativity**

ARMY PUBLIC SCHOOL GWALIOR
CLASS - IV
ACADEMIC SESSION 2024-25
WORKSHEET (SELF –ASSESSMENT)

Subject: Health and Physical Education **Assignment No. : 7**

Allotment Date: 31 December 2024

S.NO	QUESTIONS	MARKS	SKILLS/ COMPETENCIES
1.	**Tick The Correct Answer** Q-1- Which of the following is a track event? a. Shot put b. Javelin throw c. Hammer throw d. 100-meter Sprint Q-2 Usually how many lanes are there in Track? a. 09 b. 06 c.08 d. 10 Q-3- In which event of athletics Heavy metal ball use? a. Javelin throw b. Shot put c. Pole vault d. Discus throw Q-4- Which of the following is a field event? a. 100 Meter b. 1500 Meter c. 200 Meter	4	Informative

	d. Javelin throw		
2	**Fill in the blanks** Q-5- What is the shape of a track _____ (Oval, Square) Q-6 There are_____ in 4×100 M Relay (4,2) Q-7 In Track event runners run over _____. Grass, Hurdle)	**3**	**Interdisciplinary**
3	**True False** Q-8- Only boys can participate in 110 Meter Hurdle? i) True ii) False Q-9 Swimming is a track and field event? **A.** True **B.** False Q-10- Crouch start is a starting position in track and field? iv) True v) False	**3**	**Understanding**

ARMY PUBLIC SCHOOL GWALIOR
CLASS - IV
ACADEMIC SESSION 2024-25
WORKSHEET (SELF –ASSESSMENT)

Subject: Music (Dance) **Assignment No. : 7**

Allotment Date: 31 December 2024

S. NO.	QUESTIONS	MARKS	NATURE
1	**Which of the following is a string instrument?** a) Flute b) Violin. c) Trumpet d) Drums	1	Informative
2	**Which of the following instruments is played by blowing air into it?** a) Guitar b) Violin c) Trombone d) Flute.	1	Informative
3	**Tabla ka samarthan kis prakar ki dhwani utpann karta hai?** a) Vaayvi b) Ghan c) Sushir d) Avanadh.	1	Informative
4	**Flute kaunse prakar ka vadya hai?** a) Tantri b) Avanadh c) Sushir. d) Ghan	1	Informative
5	**Which of the following is not a percussion instrument?** a) Dholak b) Tabla c) Sitar. d) Mridang	1	Informative
6.	**Vadya Yantra refers to which of the following?** a) A sacred mantra b) A musical instrument. c) A dance form	1	Informative

	d) A type of meditation		
7.	**What is the primary material from which the drum is made?** a) Wood b) Metal c) Leather or synthetic material. d) Glass	1	Informative
8.	**Which of the following is NOT a type of Vadya Yantra?** a) Tuning Fork. b) Sitar c) Dholak d) Tanpura	1	Informative
9,	**The piano is classified as which type of instrument?** **a**) String instrument b) Percussion instrument c) Wind instrument d) Keyboard instrument.	1	Informative
10	**Veena kis sangeet vadya ki prakar mein aata hai?** a) Avanadh b) Ghan c) Sushir d) Tantri.	1	Informative

ARMY PUBLIC SCHOOL GWALIOR
CLASS - IV
ACADEMIC SESSION 2024-25
WORKSHEET (SELF –ASSESSMENT)

Subject: Music (Vocal) **Assignment No. : 7**

Allotment Date: 31 December 2024

S. NO.	QUESTIONS	MARKS	NATURE
1	How many notes (swar) are there in music? a) sevan b) Five	1	Informative
2	Sa, Re, ____Ga, Ma, Pa, Dha, Ni, Sa? a) Ga b) Ni	1	Informative
3	Sa, Re, Ga, Ma, ____Dha, Ni, Sa? a) Pa b) Ma	1	Informative
4	Which is the first Alankar in music? a) sa,re,ga,ma,pa,dha,ni,sa, b) sa re,re ga,ga ma, pa dha ,dha ni,ni sa,	1	Informative
5	Which is the fourthAlankar in music a) sa,re,ga,ma,pa,dha,ni,sa, b) sa re, re ga, ga ma, pa dha, dha ni, ni sa,	1	Informative
6.	Hamari _____hai hamari jaan hai? a) shaan b) maan	1	Informative
7.	Hamara ____hai? a) maan b) jaan	1	Informative
8.	Tha beat in our _____sings ? a) heart	1	Informative

	b) mouth		
9,	The journey begins with a ____ step? a) single b) Double	1	Informative
10.	We stand together to face the____:? a) future b) mirror	1	Informative