ARMY PUBLIC SCHOOL GWALIOR
CLASS - IV
ACADEMIC SESSION 2024-25
WORKSHEET (SELF –ASSESSMENT)

Subject: English **Assignment No. : 8**

Allotment Date: 31 January 2025

S. No.	Questions	Marks	Nature
1.	**Section-A** UNSEEN PASSAGE **Q.1 Read the following passage carefully and answer the following questions that follow:** Even though there are millions of large fish in the ocean, this tale is only about one, and it's a very small fish at that. This little fish had access to every weapon in the sea, but he was still unhappy. When I tell you why it wasn't, you'll laugh. He was so young, and it made him sad. i) How many fish were present in the sea? ii) In what habitat did the fish reside? iii) Who was dissatisfied? iv) Just what is this story about?	4x1=4	Information
2.	**Section-B (Writing Skills)** **Q.2 Write an application to the principal requesting him for a leave to visit your ailing uncle.**	4x1=4	Problem solving
3.	**Section-C (Grammar)** **Q.3 Fill in the blanks with can or cannot.** (i) We _____ go to the park. It's closed. (ii) _____ you drive the car? **Q.4 Fill in the blanks with suitable conjunctions.** i) I like pizza _____ ice cream. ii) It was getting late, _____ we decided to go home. **Q5 Fill in the blanks with might or may.** i) I _____ get leave on Monday. ii) The sky is black. It _____ rain tonight.	8x1=8	Understanding

	Q.6 Make sentences with the following words. i) huge ii)palace		
4.	**<u>Section-D (Literature)</u>** **Q.7 Answer the following questions.** i) What were the aliens carrying when they got down from their vehicle? ii) Why does the cuckoo come out? iii) Mention any two major causes of threat to the reef. **Q.8 Answer the following question:** (i) Do you think humans will find aliens in space in future? How should we treat them?	**4x1=4**	**HOT**

ARMY PUBLIC SCHOOL GWALIOR
CLASS - IV
ACADEMIC SESSION 2024-25
WORKSHEET (SELF –ASSESSMENT)

Subject: Hindi **Assignment No. : 8**

Allotment Date: 31 January 2025

संख्या	प्रश्न	अंक	प्रकृति
प्र1.	**निम्नलिखित मूल्यपरक प्रश्न के उत्तर दो।** केरल की संस्कृति एवं जलवायु पर तीन वाक्य लिखें ।	3x1=3	**बोधात्मक**
प्र2.	**निम्नलिखित शब्दों के अर्थ लिखो–** (क) आर्द्र – (ख) पौष्टिक – (ग) अनूठा – (घ) अशिष्ट – (ङ) दिव्य – (च) छकाना –	6x1=6	**तर्कशक्ति**
प्र 3	**"पौष्टिक भोजन का महत्व" विषय पर** 100–150 **शब्दों में अनुच्छेद लिखो** ।	5x1=5	**रचनात्मक**

प्र 4	निम्नलिखित प्रश्नों के उत्तर दो। (क) गोपाल शर्त कैसे जीता? .... (ख) राजा ने अपने आप को भाग्यशाली क्यों कहा? .... (ग) लगून किसे कहते हैं ?	3x2=6	**विश्लेषणात्मक**

ARMY PUBLIC SCHOOL GWALIOR
CLASS - IV
ACADEMIC SESSION 2024-25
WORKSHEET (SELF –ASSESSMENT)

Subject: Mathematics **Assignment No. : 8**

Allotment Date: 31 January 2025

S. NO.	QUESTIONS	MARKS	NATURE
1.	**Fill in the blanks:** (i) There is a difference of _____ minutes when the minute hand has moved from quarter to 2 to half past 2. (ii) There are _____ 50p coins in Rs30.50.	2x1=2	Understanding
2.	**Write 'True' or 'False':** (i) The numbers which follow each other successively from largest to smallest are called consecutive numbers. _____ (ii) Long hand in the clock shows the _____ hours.	2x1=2	HOTS
3.	**Match the column:** **A** **B** (i) Sunrise (a) pm (ii) Quarter past three afternoon (b) am	2x1=2	Remembering
4.	**Tick the correct answer from the given options:** (i) The cost of one pencil is Rs13.50. The cost of 14 such pencils is a) 179 b) 169 c) 170 d) 189 (ii) Even number + odd number=_____ a) odd b) even c) consecutive d) whole	2x1=2	Critical Thinking

5.	**Solve the following questions:** (i) 5 men invested Rs. 57,875 to buy a piece of land. What is the share of each of them? _____ (ii) Varun celebrated his 15th birthday on 2016. His sister Anokhi is 4 years younger to him. On which year Varun and his sister Anokhi were born? _____ (iii) Identify the rule and extend the pattern. a) 14, 39, 64, _____, _____, _____ b) 78, 63, 48, _____,_____, _____	3x2=6	Interdisciplinary
6.	**Solve the following questions:** (i) A shopkeeper sold the following items: Pen – 6 Pencil – 8 Eraser – 4 Sharpener – 3 Make a horizontal bar graph based on the above. [Scale – 1 box represents 1 item] (ii) Make a bill for the following purchase: At the townside café: • 5 pizzas each for Rs.99 • 5 cold drinks each for Rs.12 • 6 pastries each for Rs.20 • 4 packet of French fries each for Rs.60 • 6 burgers each for Rs. 29	2x3=6	Problem Solving

ARMY PUBLIC SCHOOL GWALIOR
CLASS - IV
ACADEMIC SESSION 2024-25
WORKSHEET (SELF –ASSESSMENT)

Subject: EVS **Assignment No. : 8**

Allotment Date: 31 January 2025

S. NO.	QUESTIONS	MARKS	NATURE
Q1	_____ is not an aquatic animal. a. Yak b Sea horse c. Both a and b	**1x1=1**	Information
Q2	Choose the correct option. I. ------- is potable water. a. RO b. River water c. Both 2. ------ is snow fed river. a. Krishna b. Kaveri c. Ganga	**2X1=2**	Understanding

Q3	Why are horse shoes useful for horse? _____ _____	**2x1=2**	HOT
Q4	i. Why are human beings said to be the most cruel of living beings? _____ _____ ii. What is rainwater harvesting? _____ _____	**2x2=4**	Interdisciplinary
Q5	i. What is the role of animals in transportation and travelling? _____ _____ _____	**3x2=6**	Analytical Skill
	ii. How can we show sensitivity towards animals? _____ _____		Critical Thinking and Problem Solving
Q 6.	i. What are planets? ii. Name any four southern states of India? iii. Who are cartographers? iv. Name the smallest continent? v. What is the new name of Uttkal?	**1x5=5**	Comprehension

ARMY PUBLIC SCHOOL GWALIOR
CLASS - IV
ACADEMIC SESSION 2024-25
WORKSHEET (SELF –ASSESSMENT)

Subject: Art and Work Education **Assignment No. : 8**

Allotment Date: 31 January 2025

S.NO	QUESTIONS	MARKS	SKILLS/ COMPETENCIES
1.	**What is the shape with four equal sides?** i) Rectangle **ii) Square** iii) Triangle	1	**Creativity**
2.	**Which of these is a basic shape?** **a)** Cube **b) Circle** **c)** Sphere	1	**Creativity**
3.	**A cube is a _____.** **a)** One dimensional shape **b)** Two dimensional Shape **c) Three dimensional Shape**	1	**Creativity**
4.	**What is the shape of a football?** **a)** Cube **b) Sphere** **c)** Cuboid	1	**Creativity**
5.	**What is the shape of a birthday cap?** **a) Cone** **b)** Square **c)** Circle	1	**Creativity**
6.	**Texture is the physical feel of _____.** **a) smooth** **b)** Coloured paper **c)** Painting	1	**Creativity**
7.	**Which of these is a type of Texture?** **a)** Pulp **b) Bumpy**	1	**Creativity**

	c) Line		
8.	**We can make Texture with dry brushing.** **a) True** b) False	**1**	**Creativity**
9.	**Sandpaper is very smooth.** a) True **b) False**	**1**	**Creativity**
10. A **B** C	**Which among these is the picture of Abstract Art?** 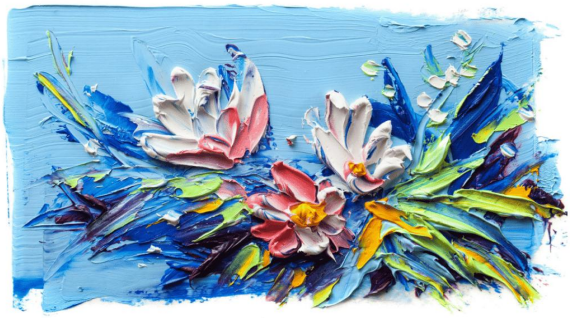 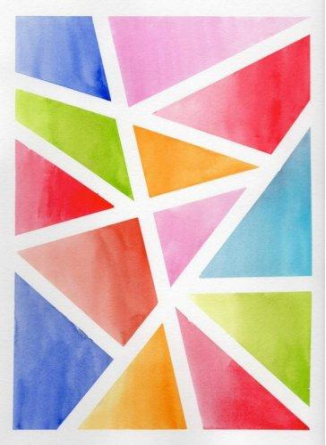 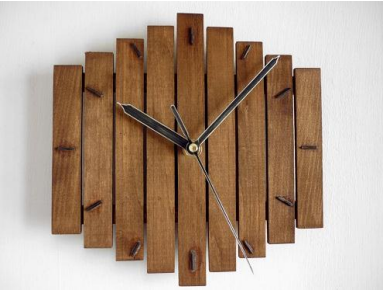	**1**	**Creativity**

ARMY PUBLIC SCHOOL GWALIOR
CLASS - IV
ACADEMIC SESSION 2024-25
WORKSHEET (SELF –ASSESSMENT)

Subject: Health and Physical Education **Assignment No. : 8**

Allotment Date: 31 January 2025

S.NO	QUESTIONS	MARKS	SKILLS/ COMPETENCIES
1.	**Tick The Correct Answer** Q-1- What is the Width of a single lane? a. 1.22 M b. 2.22 M c. 3.22 M d. 1.32 M Q-2 What is the length of Long Jump Pit? a. 11M b. 12M c.08M d. 10M Q-3- Which of the following event organise in sector? a. Javelin throw b. Shot put c. Pole vault d. High jump Q-4- Where was 2024 Olympics held? a. Mexico b. Paris c. Tokyo d. Delhi	**4**	**Informative**
2	**Fill in the blanks** Q-5- What is the shape of a Long jump Pit _____		

	(Rectangle,,Square) Q-6 Olympics held every _____ year.(4,2) Q-7 Throwing a _____ is a part of shot put event. (Stone,Ball)	**3**	**Interdisciplinary**
3	**True False** Q-8- Girls are not allowed to participate in Long Jump? i) True ii) False Q-9 Usain bolt belongs to USA? **A.** True **B.** False Q-10- Neeraj chopra won Silver medal in 2024 Olympic? iv) True v) False	**3**	**Understanding**

ARMY PUBLIC SCHOOL GWALIOR
CLASS - IV
ACADEMIC SESSION 2024-25
WORKSHEET (SELF –ASSESSMENT)

Subject: Music (Vocal) **Assignment No. : 8**

Allotment Date: 31 January 2025

S. NO.	QUESTIONS	MARKS	NATURE
1	What type of song is "Teri hai zameen "? a) Patriotic b) Prayer	1	Informative
2	Teri hai ____Tera asmaan? a) zameen b) Nadhi	1	Informative
3	Tu bada _____meharbaan tu ? a) Meharbaan b) kadradaan	1	Informative
4	Sabhi ka hai tu sabhi _____? a) Tere b) Mere	1	Informative
5	Khuda mere tu _____kar ? a) Baksheesh b) Rehamat	1	Informative
6.	Teri marjee se a malik hum is _____ main aaye hai? a) Duniya b) sansaar	1	Informative
7.	Tu apni _____ hum par rakhna ? a) Nazar b) Nigah	1	Informative
8.	How many swara are there in music? a) 2 b) 7	1	Informative

9,	Tu zindaa hai to zindagi ki _____ yakeen kar ? a) Jeet par b) Haar par	1	Informative
10.	Agar kahi hai _____ to utaar la zameen par ? a) swarg b)Nark	1	Informative

ARMY PUBLIC SCHOOL GWALIOR
CLASS - IV
ACADEMIC SESSION 2024-25
WORKSHEET (SELF –ASSESSMENT)

Subject: Dance **Assignment No. : 8**

Allotment Date: 31 January 2025

S. NO.	QUESTIONS	MARKS	NATURE
1.	**Which of the following is a classical dance form of India?** a) Salsa b) Ballet c) Bharatanatyam. d) Tango	1	**Informative**
2.	**In which classical dance form is the 'Chhau' performed?** a) Odissi b) Kathak c) Chhau. d) Kuchipudi	1	**Informative**
3.	**Which of the following is a classical dance form of India?** a) Salsa b) Kathak. c) Hip-hop d) Tango	1	**Informative**
4.	**Which of the following instruments is associated with Hindustani classical music and Kathak?** a) Tabla. b) Mridangam c) Sitar d) Sarangi	**1**	**Informative**
5.	**In Bharatanatyam, the instrument used to accompany the dance is primarily.** a) Flute b) Mridangam. c) Sarod d) Violin	**1**	**Informative**
6.	**The classical dance form 'Manipuri' originates from which state**? a) Assam b) Manipur. c) Tripura d) Nagaland	**1**	**Informative**
7.	**Which classical dance is famous for its rhythmic footwork and is traditionally performed in temples?** a) Bharatanatyam. b) Kathakali c) Kuchipudi d) Odissi	**1**	**Informative**

8.	**Which classical Indian dance form uses "Tala" (rhythm) and "Raga" (melody) as fundamental elements?** a) Kathak b) Bharatanatyam c) Kuchipudi d) All of the above.	**1**	**Informative**
9.	**Which of the following dance forms is typically performed with the accompaniment of the "Pakhawaj" drum?** a) Kathakali. b) Bharatanatyam c) Kuchipudi d) Kathak	**1**	**Informative**
10.	**The dance form "Kathakali" belongs to which state?** a) Kerala. b) Andhra Pradesh c) Maharashtra d) West Bengal	**1**	**Informative**

ARMY PUBLIC SCHOOL GWALIOR
CLASS - IV
ACADEMIC SESSION 2024-25
WORKSHEET (SELF –ASSESSMENT)

Subject: Computer **Assignment No. : 8**

Allotment Date: 31 January 2025

S.N	QUESTIONS	MARKS	NATURE
1.	Tick the correct answer. 1. _____ are used in smart homes to detect fire and gas leak incidents. a. Smart lightings b. Smoke sensors c. Smart locks 2. _____is the heart of Artificial Intelligence. a. Data b. Output c. Instruction 3. AI gives _____ from the search initiated by us. a. products b. recommendations c. hints 4. Smart virtual assistant uses _____ recognition technology to interact with users. a. vision b. face c. speech	1X4=4	Interdisciplinary
2.	Fill in the blanks. 1. AI helps social media platforms protect the user _____ and _____. 2. A smart camera gives us easy ways to access the recorded _____. 3. LUIS is an AI application developed by _____ 4. Devices installed in a smart home are interconnected through the _____.	1X4=4	Analytical Skill

3.	**Answer the following.** 1. What are the main goals of Artificial Intelligence? 2. How does the LUIS app work?	1 X2=2	Analytical Skill